**Practice Problem 1**

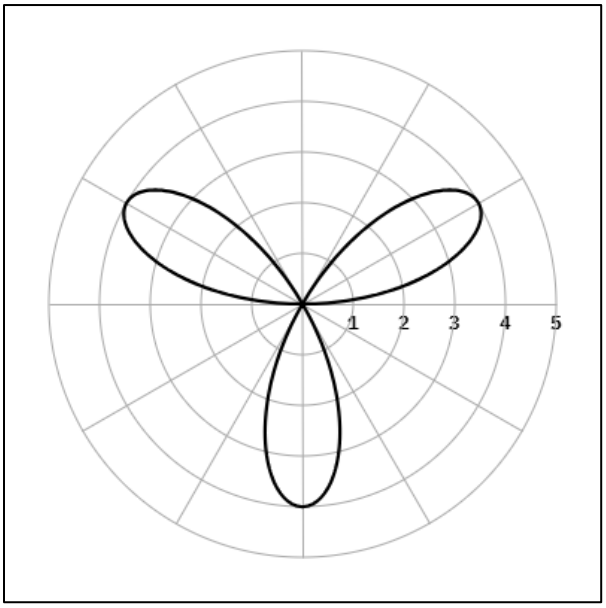


The figure shows the graph of a polar function $r = f(\theta)$, for $0 \leq \theta \leq \pi$. Which of the following could be an expression for $f(\theta)$?

A. $f(\theta) = 4sin(3\vartheta)$

B. $f(\theta) = 4sin(6\vartheta)$

C. $f(\theta) = 4cos(3\vartheta)$

D. $f(\theta) = 4cos(6\vartheta)$

©2024 Texas Instruments Incorporated

**Practice Problem 2**

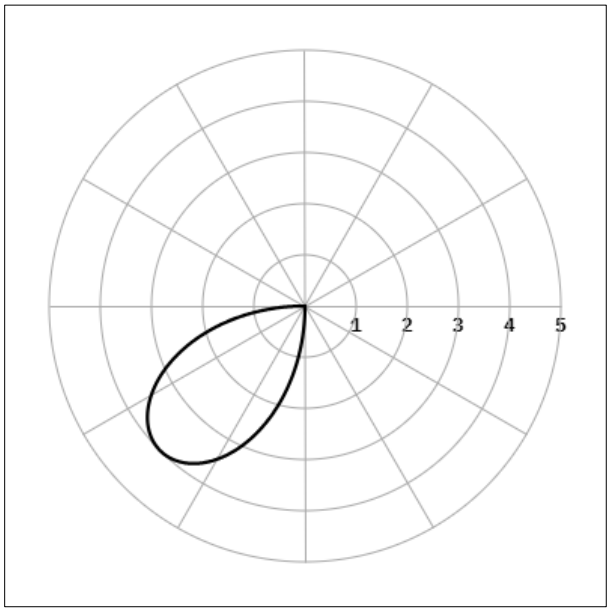


A portion of the graph of the polar function $r = f(\theta)$, where $f(\theta) = 4sin(2\theta)$, is shown in the polar coordinate system for $a \leq \theta \leq b$. If $0 \leq a < b \leq 2\pi$, which of the following could be the values of $a$ and $b$?

A. $a = \frac{\pi}{2}$ and $b = \pi$

B. $a = \frac{\pi}{4}$ and $b = \frac{3\pi}{4}$

C. $a = \frac{\pi}{2}$ and $b = \frac{3\pi}{2}$

D. $a = \pi$ and $b = \frac{3\pi}{2}$

©2024 Texas Instruments Incorporated

## Solutions:

**Practice Problem 1 Solution:**

A. $f(\theta) = 4sin(3\vartheta)$

This is the graph of a polar rose in the form of $f(\theta) = asin(n\vartheta)$. The length from the pole to the tip of a petal is 4 units so $a = 4$. There are an odd number of petals so $n$ represents the number of petals and $n = 3$.

**Practice Problem 2 Solution:**

D. $a = \pi$ and $b = \frac{3\pi}{2}$

| | |
|---|---|
| The graph of the sinusoidal function $f(\theta x) = 4sin(2x)$ shown to the right is positive on the interval $\left[\pi, \frac{3\pi}{2}\right]$. On the interval $\left[\pi, \frac{3\pi}{2}\right]$ the polar rose has values of $r$ which are positive so the points of the polar rose would be graphed in quadrant 3. | 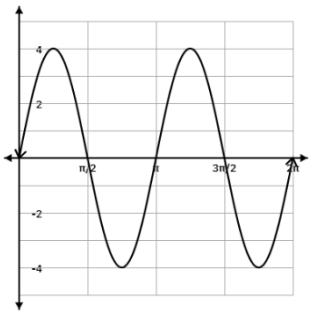 |

| This is the graph corresponding to choice A. | This is the graph corresponding to choice B. | This is the graph corresponding to choice C. |
|---|---|---|
| 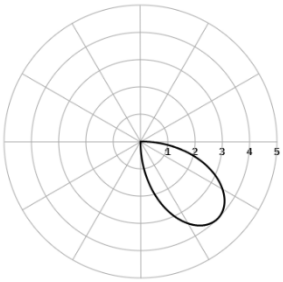 | 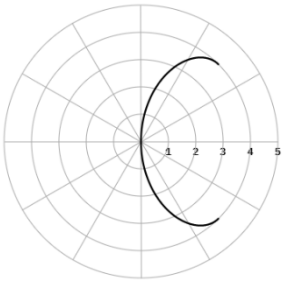 | 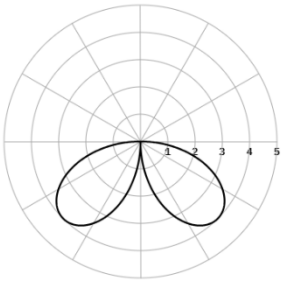 |

***Note: This activity has been developed independently by Texas Instruments.* AP is a registered trademark of the College Board, which was not involved in the production of, and does not endorse, this product. Policies subject to change. Visit www.collegeboard.org.